2D Shapes

1.

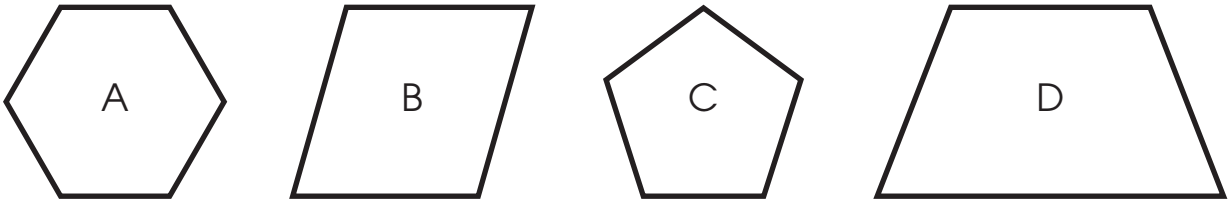

Trapezium	**Parallelogram**
Pentagon	**Hexagon**

Use the names given in the table to name the following polygons:

2. Draw the following shapes:

2.1 Four different triangles

2.2 Four different octagons

3.

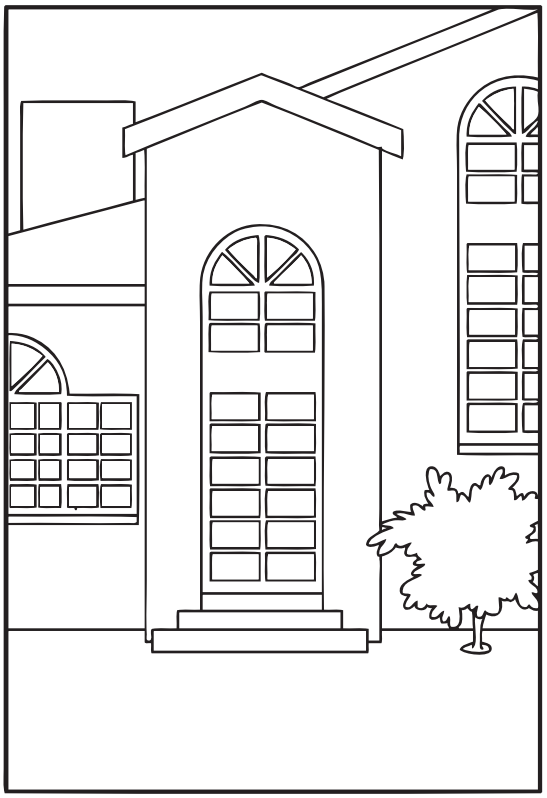

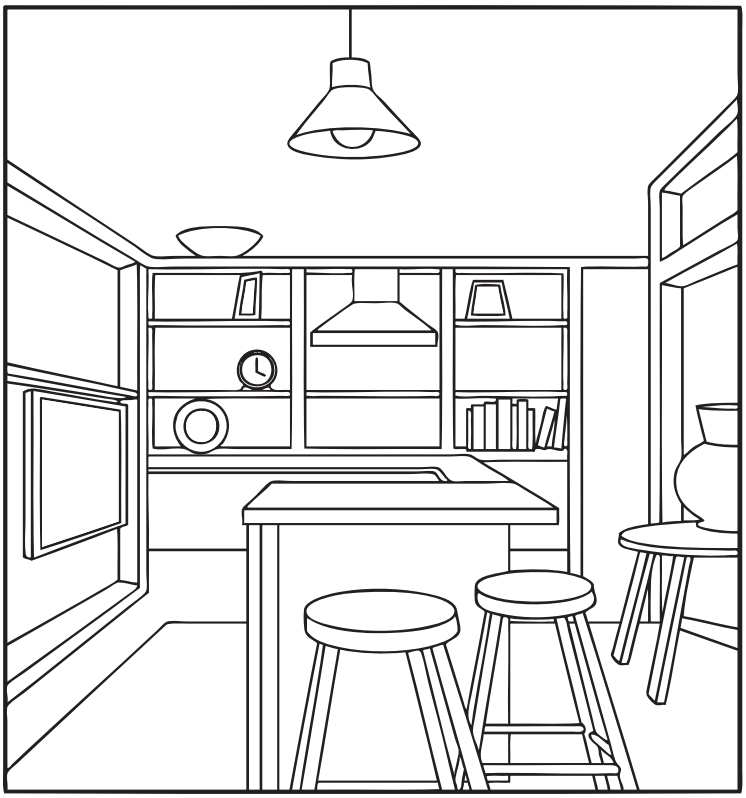

Make a list of all the shapes in these pictures.

.....

.....

.....

.....

.....

.....