# Addition

Name:

Count the shapes in the square on the left and write the number on the line. Draw the answer in the block on the right and write the number on the line.

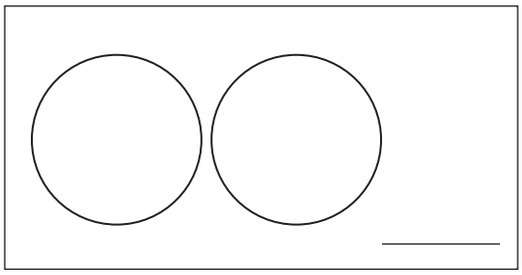

2 more

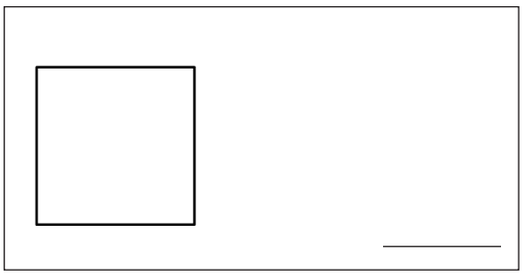

1 more

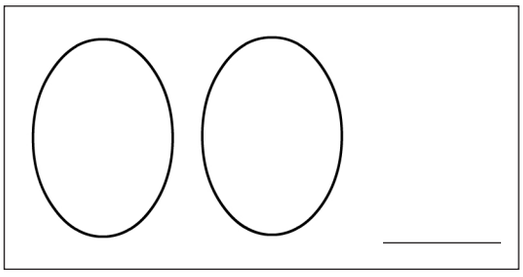

3 more

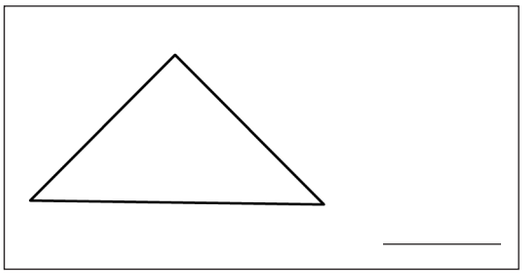

4 more

© e-classroom 2013